GRADE- 4

TIME

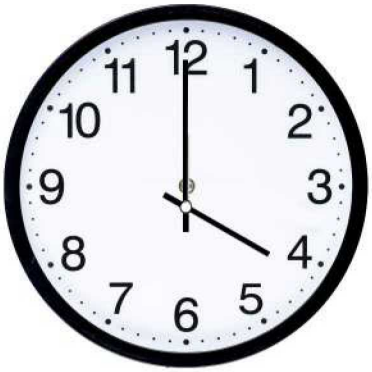

Write the time shown by each clock in both numbers and words.

:

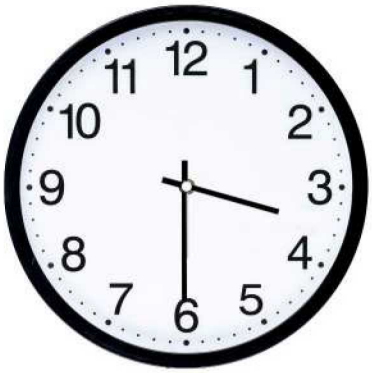

:

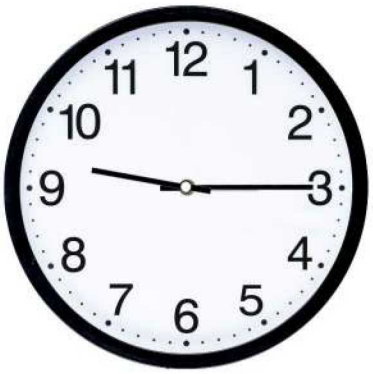

:

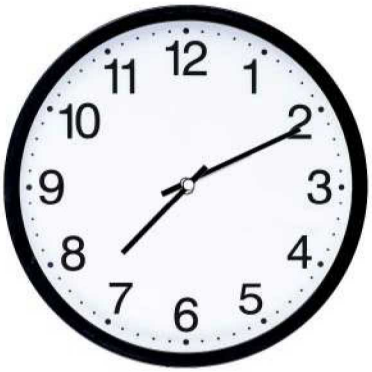

:

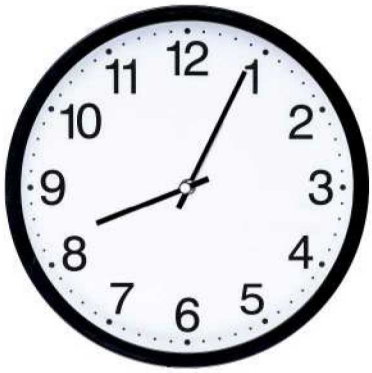

:

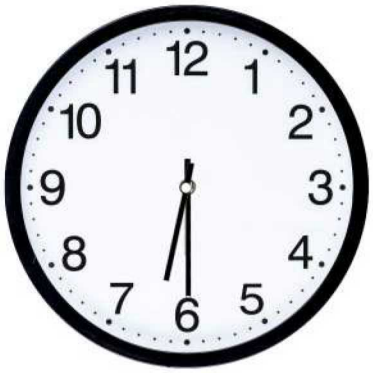

:

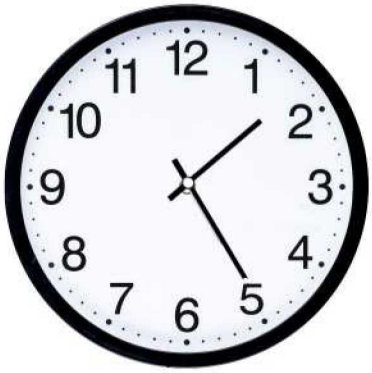

:

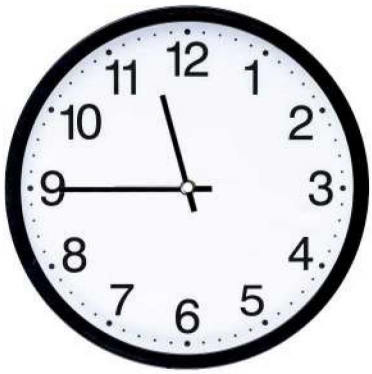

:

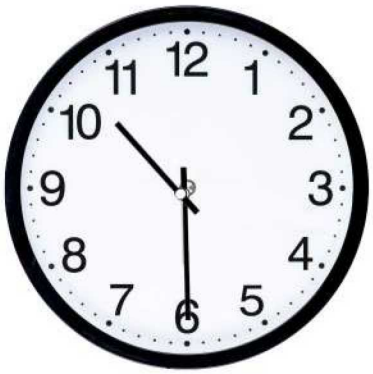

:

© Copyright 2024 superiorscholar.com | All Right Reserved

GRADE- 4

ANSWERS

Write the time shown by each clock in both numbers and words.

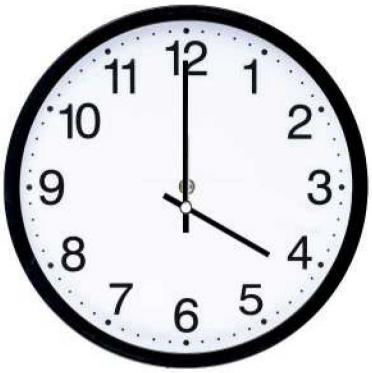

4 : 00

Four O'Clock

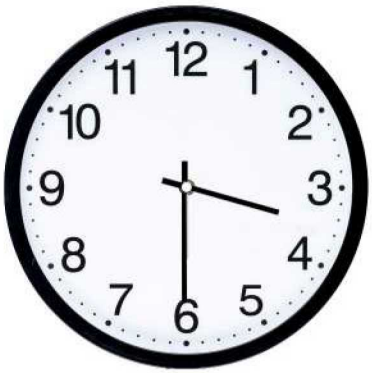

3 : 30

Half past Three

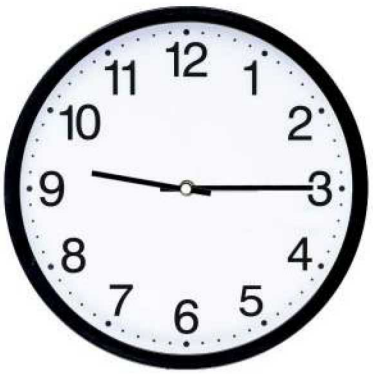

9 : 15

Quarter past Nine

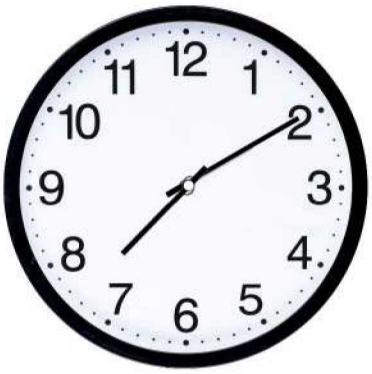

7 : 10

Ten past Seven

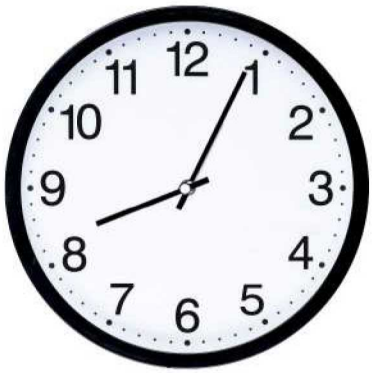

8 : 05

Five past Eight

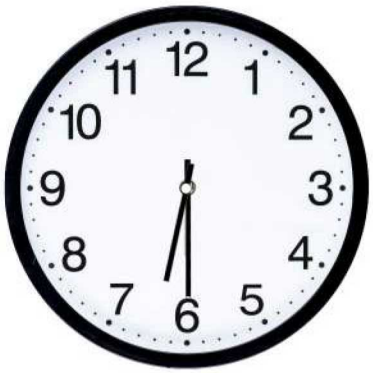

6 : 30

Half past Six

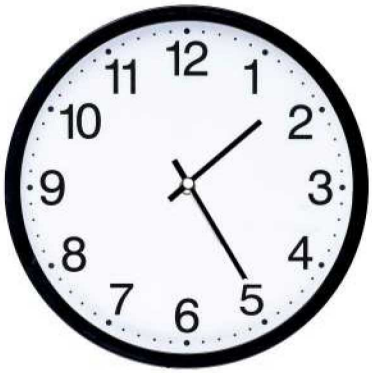

1 : 25

Twenty Five past One

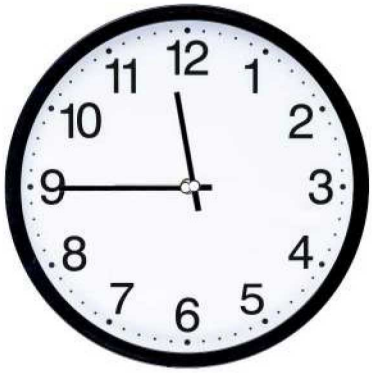

11 : 45

Quarter to Twelve

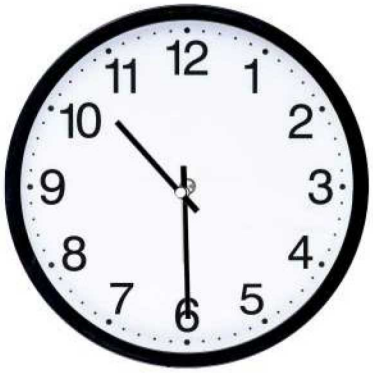

10 : 30

Half past Ten

© Copyright 2024 superiorscholar.com | All Right Reserved