GRADE- 4

AREA USING GRID

Area is the measure of the region inside a plane figure.

Use each ☐ as the unit in each exercise below. Find the area of each figure.

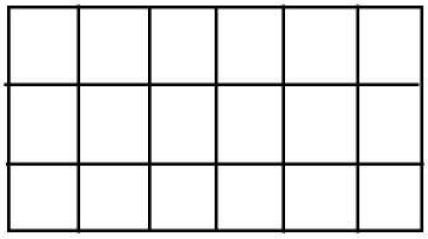

Area = _____ cm^2

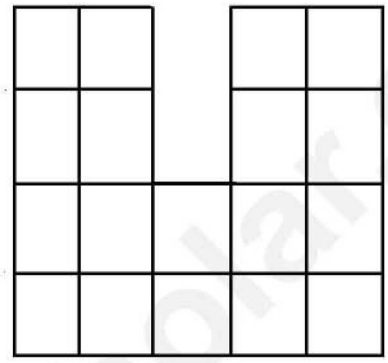

Area = _____ cm^2

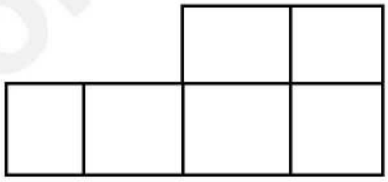

Area = _____ cm^2

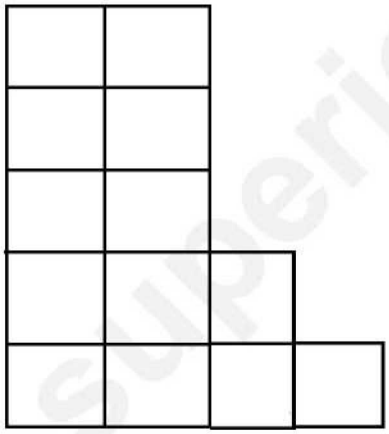

Area = _____ cm^2

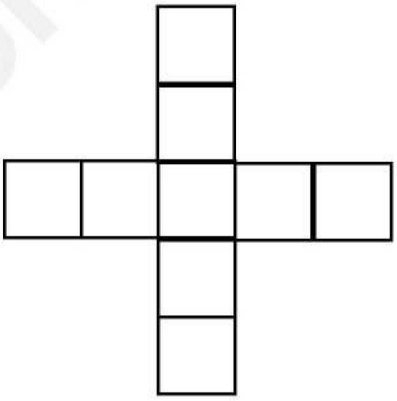

Area = _____ cm^2

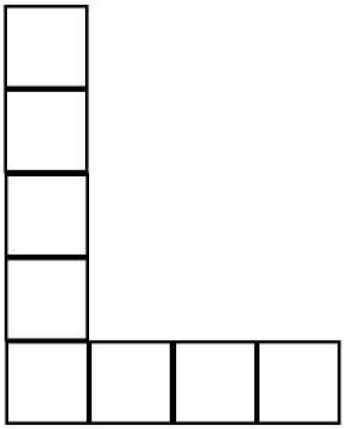

Area = _____ cm^2

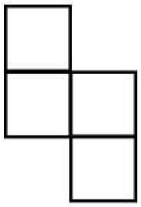

Area = _____ cm^2

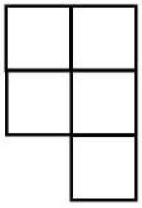

Area = _____ cm^2

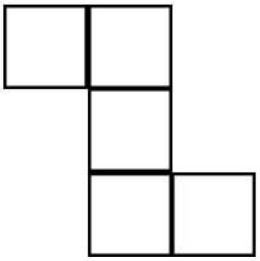

Area = _____ cm^2

© Copyright 2024 superiorscholar.com | All Right Reserved

superiorscholar.com